E – Transformations

Ex. 1

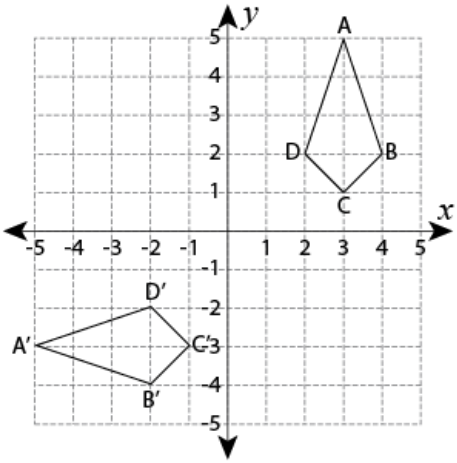

What transformation takes ABCD to A'B'C'D'?

Ex. 2

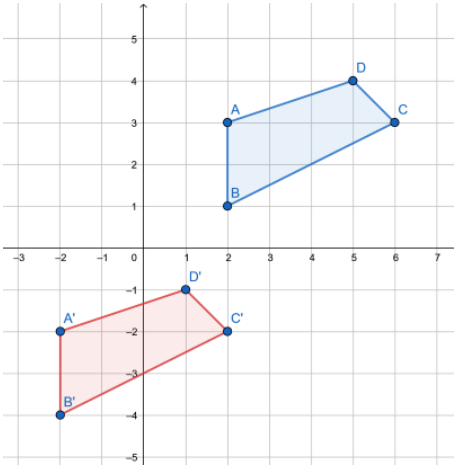

What transformation takes ABCD to A'B'C'D'?

Ex. 3

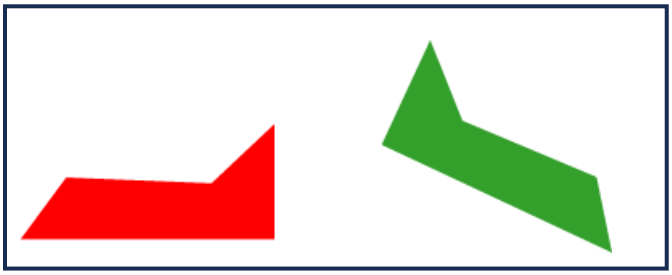

Determine if the two shapes are congruent. You may use tracing paper. Explain your reasoning.

Ex. 4

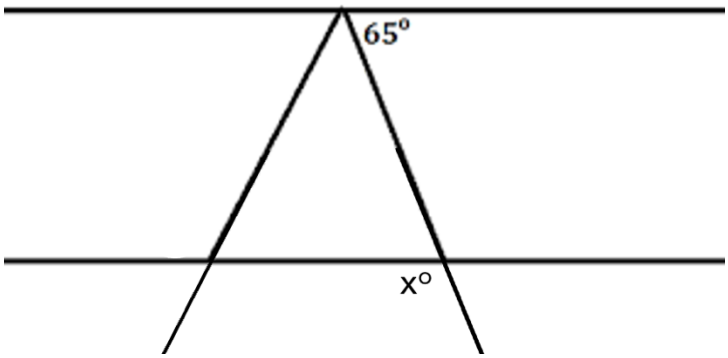

Find the measure of angle x.